Elapsed Time

1.

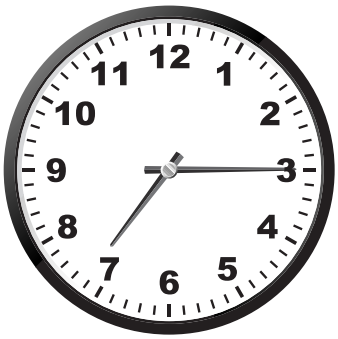

Chris awoke at 7:15 A.M. He had 1 hour and 15 minutes before he had to leave for school. What time did Chris need to leave for school?

A. 8:15 A.M.
B. 8:30 A.M.
C. 9:15 A.M.
D. 9:30 A.M.

2.

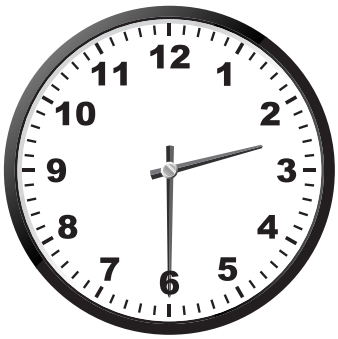

Mary wanted to bake a cake for her mother. She put the cake in the oven at 2:30 P.M. The directions said the cake should bake for 50 minutes. What time should Mary take the cake out of the oven?

A. 3:10 P.M.
B. 3:15 P.M.
C. 3:20 P.M.
D. 3:30 P.M.

3.

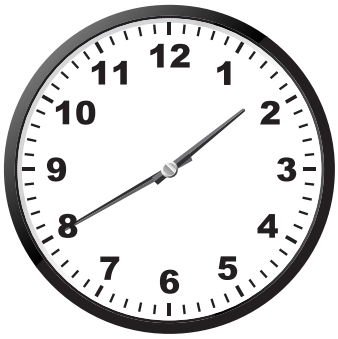

Mark's mother dropped him off at a birthday party at 1:40 P.M. She picked him up at 4:15 P.M. How long did Mark stay at the party?

A. 2 hours 35 minutes
B. 2 hours 30 minutes
C. 2 hours 20 minutes
D. 1 hour 35 minutes

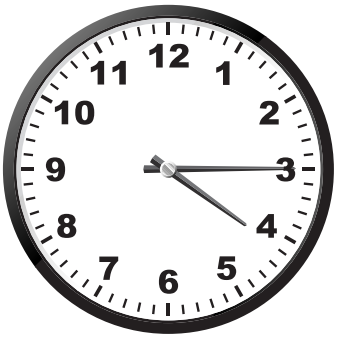

Copyright© 2009 www.mathnook.com

4.

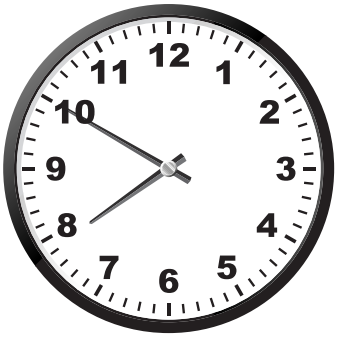

Sue and Randall started watching a movie at 7:50 P.M. The movie ended at 10:10 P.M. How long did the movie last?

A. 1 hour 20 minutes
B. 1 hour 50 minutes
C. 2 hours 10 minutes
D. 2 hours 20 minutes

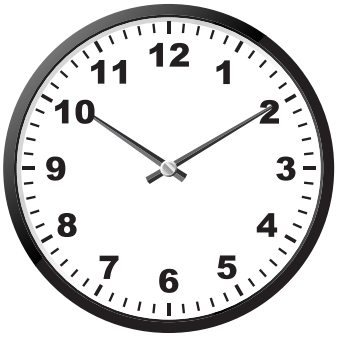

5. Kristi had cheerleading practice every day for 70 minutes. If practice was over at 5:00 P.M., what time did cheerleading practice begin?

A. 3:15 P.M.
B. 3:45 P.M.
C. 3:50 P.M.
D. 6:10 P.M.

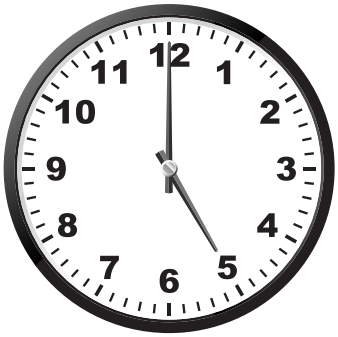

6. Last summer Bonnie took cake decorating classes three times a week. The class began at 9:00 A.M. and ended at 10:45 A.M. How long did Bonnie's decorating class last?

A. 1 hour 20 minutes
B. 1 hour 30 minutes
C. 1 hour 45 minutes
D. 1 hour 50 minutes

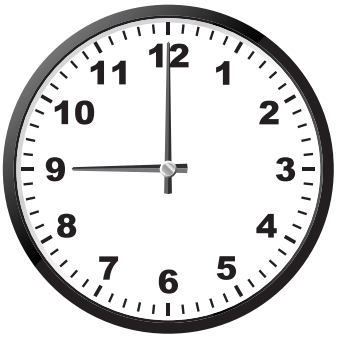

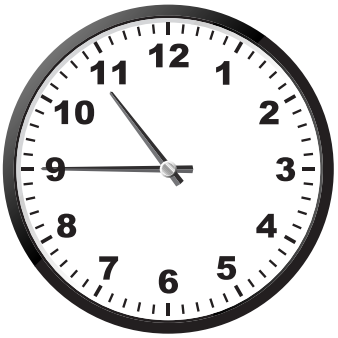

Copyright© 2009 www.mathnook.com

7. Alan's mother works part time at an elementary school. She begins work at 7:45 A.M. and leaves work at 11:15 A.M. How long does Alan's mother work every day?

A. 3 hours 30 minutes
B. 3 hours 20 minutes
C. 3 hours 15 minutes
D. 2 hours 30 minutes

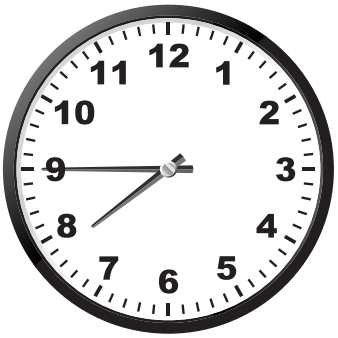

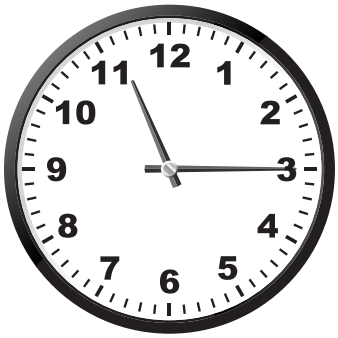

8. Juan goes to bed every night at 9:30 P.M. His alarm clock wakes him up for school at 7:00 A.M. How long does Juan sleep at night?

A. 8 hours 30 minutes
B. 9 hours 30 minutes
C. 3 hours 15 minutes
D. 2 hours 30 minutes

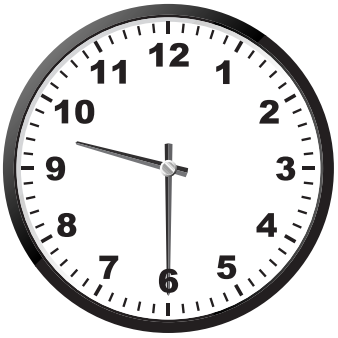

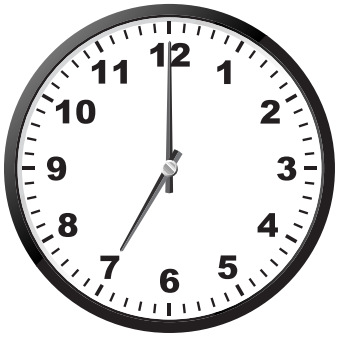

9.

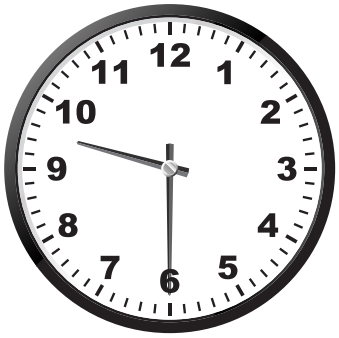

Pat spends every Saturday morning with her aunt. Her father drops her off at 9:30 A.M. He picks her up about an hour and forty-five minutes later. What time does Pat's father pick her up?

A. 10:15 A.M.
B. 11:15 A.M.
C. 11:20 A.M.
D. 11:25 A.M.

Copyright© 2009 www.mathnook.com

10.

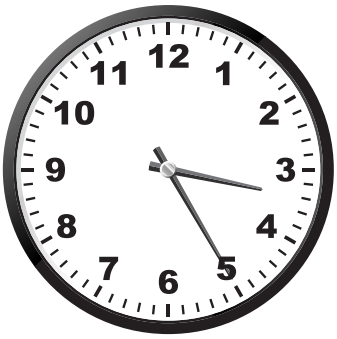

Maria likes to run 45 minutes in the park on Saturdays and Sundays. If she stops running at 3:25 P.M., what time did she begin running?

A. 4:10 P.M.
B. 3:45 P.M.
C. 2:50 P.M.
D. 2:40 P.M.

11.

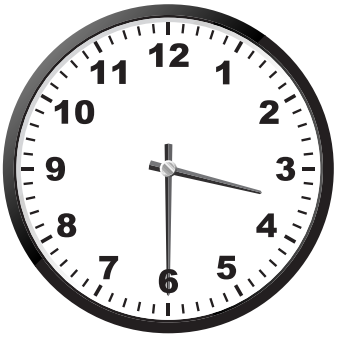

Corey plans to take a plane trip with his parents to Seattle, Washington. They must be at the airport by 3:30 P.M. If it takes 40 minutes to get to the airport, what time must they leave their house?

A. 4:10 P.M.
B. 3:10 P.M.
C. 3:00 P.M.
D. 2:50 P.M.

12.

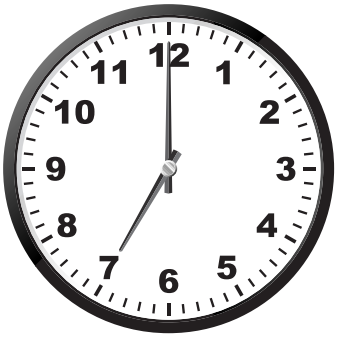

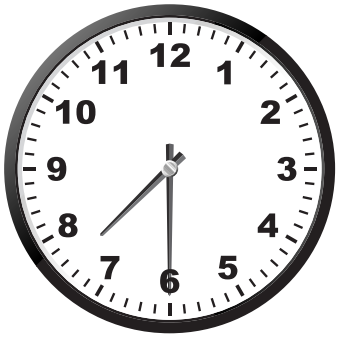

Tommy reads from 7:00 P.M. to 7:30 P.M. every night before he goes to bed. If he reads Monday through Friday, how long will he have read by the end of Friday?

A. 1 hour 30 minutes
B. 2 hours
C. 2 hours 30 minutes
D. 3 hours 30 minutes

Copyright© 2009 www.mathnook.com

13.

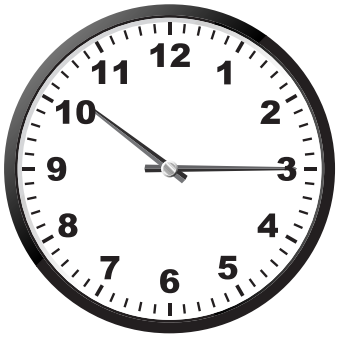

Kristin met her friends at the mall at 10:15 A.M. They left after shopping for three and a half hours. What time did they leave the mall?

A. 1:45 P.M.
B. 1:30 P.M.
C. 1:15 P.M.
D. 1:00 P.M.

14.

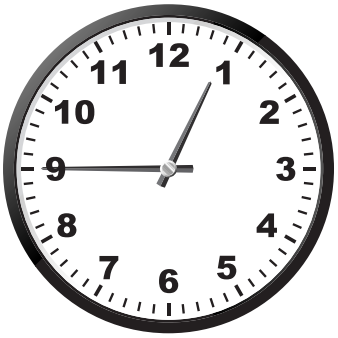

On Saturday, Dustin practiced with his band for two hours and ten minutes. They started practice at 12:45 P.M. What time did they finish with band practice?

A. 2:45 P.M.
B. 2:50 P.M.
C. 2:55 P.M.
D. 1:00 P.M.

15.

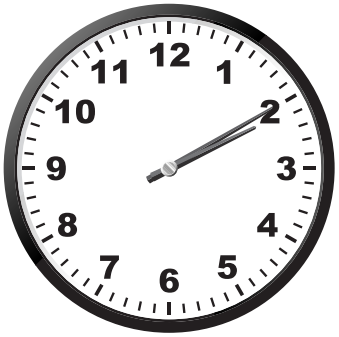

Michele loves to decorate houses in her spare time. Christine has asked Michele to decorate her living room as a surprise for her mother. Michele spent about one hour and forty minutes decorating. If she began decorating at 2:10 P.M., what time did she finish decorating Christine's living room?

A. 3:50 P.M.
B. 3:45 P.M.
C. 3:40 P.M.
D. 3:30 P.M.

Copyright© 2009 www.mathnook.com

16.

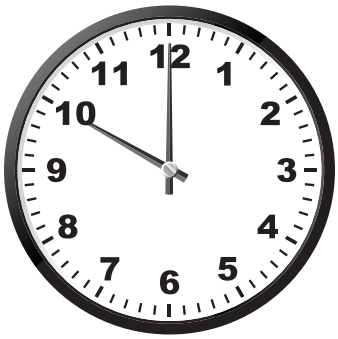

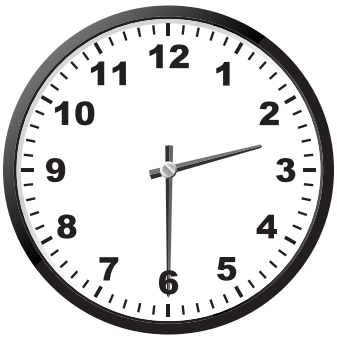

Jeff made extra money during the summer by mowing grass. On Saturdays he mows from 10:00 A.M. to 2:30 P.M. How long does he mow on Saturdays?

A. 3 hours 30 minutes
B. 4 hours 30 minutes
C. 4 hours 40 minutes
D. 5 hours 30 minutes

17.

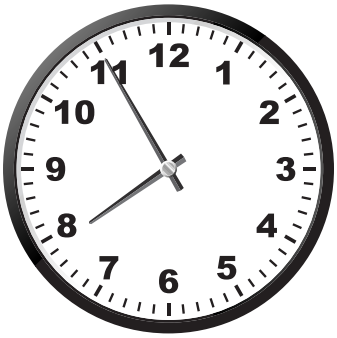

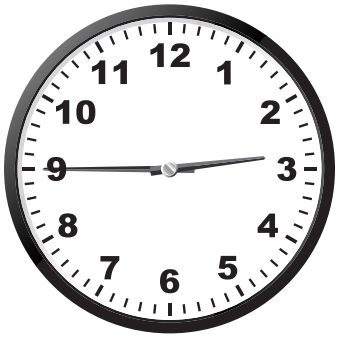

Ana arrives at school at 7:55 A.M. She leaves school at 2:45 P.M. How long is Ana at school every day?

A. 6 hours 50 minutes
B. 6 hours 45 minutes
C. 5 hours 50 minutes
D. 5 hours 45 minutes

18. Jim and his friends like to get together to practice playing their guitars. They play about 80 minutes every Wednesday night. If they finish playing at 9:00 P.M., what time do they begin?

A. 8:40 P.M.
B. 7:50 P.M.
C. 7:45 P.M.
D. 7:40 P.M.

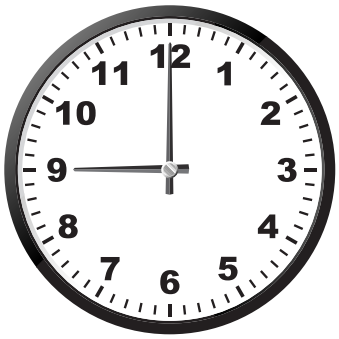

Copyright© 2009 www.mathnook.com

19. Lee's grandfather likes to work in the yard on the weekends. If he spends two hours and twenty minutes in the yard and finishes at 3:30 P.M., what time did he begin working in the yard?

A. 1:30 P.M.
B. 1:20 P.M.
C. 1:10 P.M.
D. 1:00 P.M.

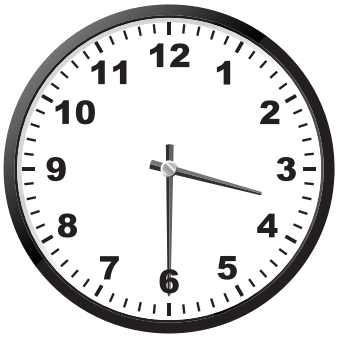

20. Ashley baby-sits for a family in her neighborhood. Tuesday night she stayed with the children for three and a half hours. She started her baby-sitting job at 6:20 P.M. What time did Ashley finish baby-sitting on Tuesday night?

A. 10:00 P.M.
B. 9:50 P.M.
C. 9:45 P.M.
D. 9:20 P.M.

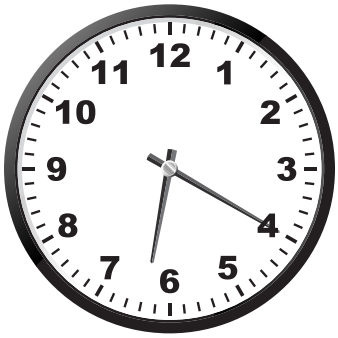

21. Casey and Abbey worked on a project for science class on Saturday. They started working after lunch at about 12:35 P.M. They finished their project at 5:45 P.M. How long did they spend working on their project?

A. 4 hours 10 minutes
B. 5 hours
C. 5 hours 5 minutes
D. 5 hours 10 minutes

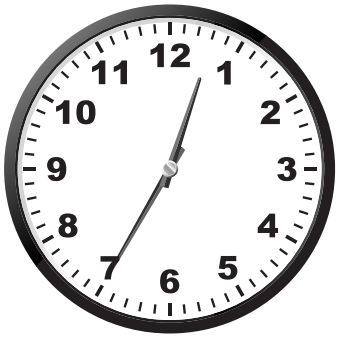

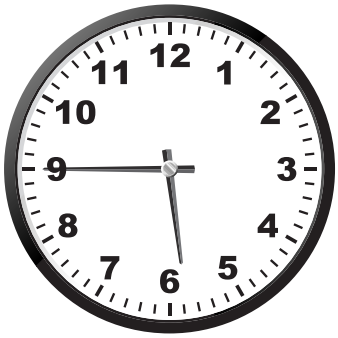

Copyright© 2009 www.mathnook.com

22. Danny and Carl love to golf on Saturday mornings. Danny plans to meet Carl this Saturday at 10:40 A.M. If they golf for two hours and 25 minutes, what time will they be finished?

A. 12:00 P.M.
B. 12:05 P.M.
C. 1:05 P.M.
D. 1:10 P.M.

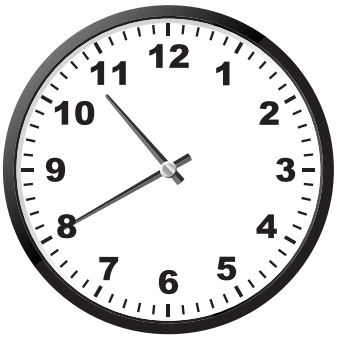

23.

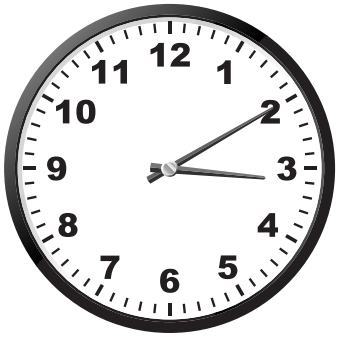

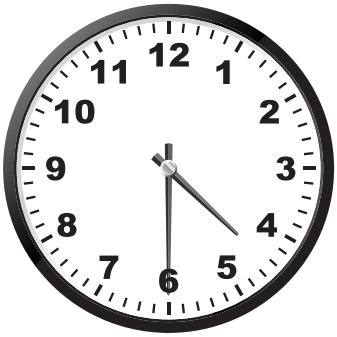

Luis plans to attend his son's football game this afternoon. He is flying in from out of town and will arrive at the airport at 3:10 P.M. The football game will begin at 4:30 P.M. How long will Luis have to get to the game if he arrives at the airport on time?

A. 2 hours 20 minutes
B. 1 hour 20 minutes
C. 1 hour 15 minutes
D. 1 hour 10 minutes

24.

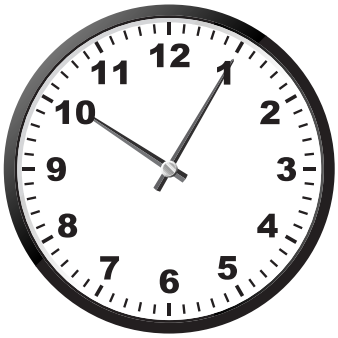

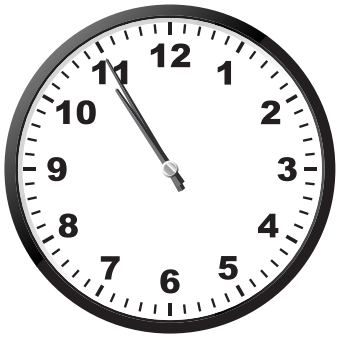

Frank began taking his math test at 10:05 A.M. If he finished his test at 10:55 A.M., how long did it take him to finish his test?

A. 45 minutes
B. 45 minutes
C. 50 minutes
D. 1 hour 50 minutes

Copyright© 2009 www.mathnook.com

25.

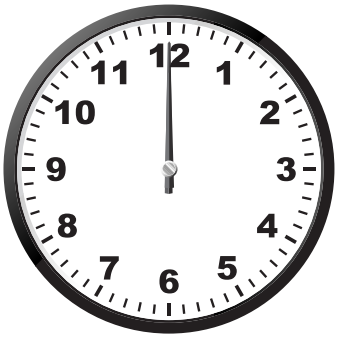

Sunday afternoon Maria and her family went to the park downtown. They had a picnic lunch and played games while they were there. They arrived at the park at 12:00 P.M. They were at the park for about two hours and forty minutes. What time did they leave the park?

A. 1:40 P.M.
B. 2:40 P.M.
C. 2:45 P.M.
D. 3:40 P.M.

Copyright© 2009 www.mathnook.com

Elapsed Time
Answer Key

1. B
2. C
3. A
4. D
5. C
6. C
7. A
8. B
9. B
10. D
11. D
12. C
13. A
14. C
15. A
16. B
17. A
18. D
19. C
20. B
21. D
22. C
23. B
24. C
25. B

Copyright© 2009 www.mathnook.com

Elapsed Time

1. Chris awoke at 7:15 A.M. He had 1 hour and 15 minutes before he had to leave for school. What time did Chris need to leave for school?

   A. 8:15 A.M.
   B. 8:30 A.M.
   C. 9:15 A.M.
   D. 9:30 A.M.

2. Mary wanted to bake a cake for her mother. She put the cake in the oven at 2:30 P.M. The directions said the cake should bake for 50 minutes. What time should Mary take the cake out of the oven?

   A. 3:10 P.M.
   B. 3:15 P.M.
   C. 3:20 P.M.
   D. 3:30 P.M.

3. Mark's mother dropped him off at a birthday party at 1:40 P.M. She picked him up at 4:15 P.M. How long did Mark stay at the party?

   A. 2 hours 35 minutes
   B. 2 hours 30 minutes
   C. 2 hours 20 minutes
   D. 1 hour 35 minutes

Copyright© 2009 www.mathnook.com

4. Sue and Randall started watching a movie at 7:50 P.M. The movie ended at 10:10 P.M. How long did the movie last?

A. 1 hour 20 minutes
B. 1 hour 50 minutes
C. 2 hours 10 minutes
D. 2 hours 20 minutes

5. Kristi had cheerleading practice every day for 70 minutes. If practice was over at 5:00 P.M., what time did cheerleading practice begin?

A. 3:15 P.M.
B. 3:45 P.M.
C. 3:50 P.M.
D. 6:10 P.M

6. Last summer Bonnie took cake decorating classes three times a week. The class began at 9:00 A.M. and ended at 10:45 A.M. How long did Bonnie's decorating class last?

A. 1 hour 20 minutes
B. 1 hour 30 minutes
C. 1 hour 45 minutes
D. 1 hour 50 minutes

Copyright© 2009 www.mathnook.com

7. Alan's mother works part time at an elementary school. She begins work at 7:45 A.M. and leaves work at 11:15 A.M. How long does Alan's mother work every day?

A. 3 hours 30 minutes
B. 3 hours 20 minutes
C. 3 hours 15 minutes
D. 2 hours 30 minutes

8. Juan goes to bed every night at 9:30 P.M. His alarm clock wakes him up for school at 7:00 A.M. How long does Juan sleep at night?

A. 8 hours 30 minutes
B. 9 hours 30 minutes
C. 3 hours 15 minutes
D. 2 hours 30 minutes

9. Pat spends every Saturday morning with her aunt. Her father drops her off at 9:30 A.M. He picks her up about an hour and forty-five minutes later. What time does Pat's father pick her up?

A. 10:15 A.M.
B. 11:15 A.M.
C. 11:20 A.M.
D. 11:25 A.M.

Copyright© 2009 www.mathnook.com

10. Maria likes to run 45 minutes in the park on Saturdays and Sundays. If she stops running at 3:25 P.M., what time did she begin running?

A. 4:10 P.M.
B. 3:45 P.M.
C. 2:50 P.M.
D. 2:40 P.M.

11. Corey plans to take a plane trip with his parents to Seattle, Washington. They must be at the airport by 3:30 P.M. If it takes 40 minutes to get to the airport, what time must they leave their house?

A. 4:10 P.M.
B. 3:10 P.M.
C. 3:00 P.M.
D. 2:50 P.M.

12. Tommy reads from 7:00 P.M. to 7:30 P.M. every night before he goes to bed. If he reads Monday through Friday, how long will he have read by the end of Friday?

A. 1 hour 30 minutes
B. 2 hours
C. 2 hours 30 minutes
D. 3 hours 30 minutes

Copyright© 2009 www.mathnook.com

13. Kristin met her friends at the mall at 10:15 A.M. They left after shopping for three and a half hours. What time did they leave the mall?

A. 1:45 P.M.
B. 1:30 P.M.
C. 1:15 P.M.
D. 1:00 P.M.

14. On Saturday, Dustin practiced with his band for two hours and ten minutes. They started practice at 12:45 P.M. What time did they finish with band practice?

A. 2:45 P.M.
B. 2:50 P.M.
C. 2:55 P.M.
D. 1:00 P.M.

15. Michele loves to decorate houses in her spare time. Christine has asked Michele to decorate her living room as a surprise for her mother. Michele spent about one hour and forty minutes decorating. If she began decorating at 2:10 P.M., what time did she finish decorating Christine's living room?

A. 3:50 P.M.
B. 3:45 P.M.
C. 3:40 P.M.
D. 3:30 P.M.

Copyright© 2009 www.mathnook.com

16. Jeff made extra money during the summer by mowing grass. On Saturdays he mows from 10:00 A.M. to 2:30 P.M. How long does he mow on Saturdays?

A. 3 hours 30 minutes
B. 4 hours 30 minutes
C. 4 hours 40 minutes
D. 5 hours 30 minutes

17. Ana arrives at school at 7:55 A.M. She leaves school at 2:45 P.M. How long is Ana at school every day?

A. 6 hours 50 minutes
B. 6 hours 45 minutes
C. 5 hours 50 minutes
D. 5 hours 45 minutes

18. Jim and his friends like to get together to practice playing their guitars. They play about 80 minutes every Wednesday night. If they finish playing at 9:00 P.M., what time do they begin?

A. 8:40 P.M.
B. 7:50 P.M.
C. 7:45 P.M.
D. 7:40 P.M.

Copyright© 2009 www.mathnook.com

19. Lee's grandfather likes to work in the yard on the weekends. If he spends two hours and twenty minutes in the yard and finishes at 3:30 P.M., what time did he begin working in the yard?

A. 1:30 P.M.
B. 1:20 P.M.
C. 1:10 P.M.
D. 1:00 P.M.

20. Ashley baby-sits for a family in her neighborhood. Tuesday night she stayed with the children for three and a half hours. She started her baby-sitting job at 6:20 P.M. What time did Ashley finish baby-sitting on Tuesday night?

A. 10:00 P.M.
B. 9:50 P.M.
C. 9:45 P.M.
D. 9:20 P.M.

21. Casey and Abbey worked on a project for science class on Saturday. They started working after lunch at about 12:35 P.M. They finished their project at 5:45 P.M. How long did they spend working on their project?

A. 4 hours 10 minutes
B. 5 hours
C. 5 hours 5 minutes
D. 5 hours 10 minutes

Copyright© 2009 www.mathnook.com

22. Danny and Carl love to golf on Saturday mornings. Danny plans to meet Carl this Saturday at 10:40 A.M. If they golf for two hours and 25 minutes, what time will they be finished?

A. 12:00 P.M.
B. 12:05 P.M.
C. 1:05 P.M.
D. 1:10 P.M.

23. Luis plans to attend his son's football game this afternoon. He is flying in from out of town and will arrive at the airport at 3:10 P.M. The football game will begin at 4:30 P.M. How long will Luis have to get to the game if he arrives at the airport on time?

A. 2 hours 20 minutes
B. 1 hour 20 minutes
C. 1 hour 15 minutes
D. 1 hour 10 minutes

24. Frank began taking his math test at 10:05 A.M. If he finished his test at 10:55 A.M., how long did it take him to finish his test?

A. 45 minutes
B. 45 minutes
C. 50 minutes
D. 1 hour 50 minutes

Copyright© 2009 www.mathnook.com

25. Sunday afternoon Maria and her family went to the park downtown. They had a picnic lunch and played games while they were there. They arrived at the park at 12:00 P.M. They were at the park for about two hours and forty minutes. What time did they leave the park?

A. 1:40 P.M.
B. 2:40 P.M.
C. 2:45 P.M.
D. 3:40 P.M.

Copyright© 2009 www.mathnook.com

Elapsed Time
Answer Key

1. B
2. C
3. A
4. D
5. C
6. C
7. A
8. B
9. B
10. D
11. D
12. C
13. A
14. C
15. A
16. B
17. A
18. D
19. C
20. B
21. D
22. C
23. B
24. C
25. B

Copyright© 2009 www.mathnook.com

Elapsed Time

1. Chris awoke at 7:15 A.M. He had 1 hour and 15 minutes before he had to leave for school. What time did Chris need to leave for school?

2. Mary wanted to bake a cake for her mother. She put the cake in the oven at 2:30 P.M. The directions said the cake should bake for 50 minutes. What time should Mary take the cake out of the oven?

3. Mark's mother dropped him off at a birthday party at 1:40 P.M. She picked him up at 4:15 P.M. How long did Mark stay at the party?

4. Sue and Randall started watching a movie at 7:50 P.M. The movie ended at 10:10 P.M. How long did the movie last?

5. Kristi had cheerleading practice every day for 70 minutes. If practice was over at 5:00 P.M., what time did cheerleading practice begin?

6. Last summer Bonnie took cake decorating classes three times a week. The class began at 9:00 A.M. and ended at 10:45 A.M. How long did Bonnie's decorating class last?

7. Alan's mother works part time at an elementary school. She begins work at 7:45 A.M. and leaves work at 11:15 A.M. How long does Alan's mother work every day?

Copyright© 2009 www.mathnook.com

8. Juan goes to bed every night at 9:30 P.M. His alarm clock wakes him up for school at 7:00 A.M. How long does Juan sleep at night?

9. Pat spends every Saturday morning with her aunt. Her father drops her off at 9:30 A.M. He picks her up about an hour and forty-five minutes later. What time does Pat's father pick her up?

10. Maria likes to run 45 minutes in the park on Saturdays and Sundays. If she stops running at 3:25 P.M., what time did she begin running?

11. Corey plans to take a plane trip with his parents to Seattle, Washington. They must be at the airport by 3:30 P.M. If it takes 40 minutes to get to the airport, what time must they leave their house?

12. Tommy reads from 7:00 P.M. to 7:30 P.M. every night before he goes to bed. If he reads Monday through Friday, how long will he have read by the end of Friday?

13. Kristin met her friends at the mall at 10:15 A.M. They left after shopping for three and a half hours. What time did they leave the mall?

14. On Saturday, Dustin practiced with his band for two hours and ten minutes. They started practice at 12:45 P.M. What time did they finish with band practice?

Copyright© 2009 www.mathnook.com

15. Michele loves to decorate houses in her spare time. Christine has asked Michele to decorate her living room as a surprise for her mother. Michele spent about one hour and forty minutes decorating. If she began decorating at 2:10 P.M., what time did she finish decorating Christine's living room?

16. Jeff made extra money during the summer by mowing grass. On Saturdays he mows from 10:00 A.M. to 2:30 P.M. How long does he mow on Saturdays?

17. Ana arrives at school at 7:55 A.M. She leaves school at 2:45 P.M. How long is Ana at school every day?

18. Jim and his friends like to get together to practice playing their guitars. They play about 80 minutes every Wednesday night. If they finish playing at 9:00 P.M., what time do they begin?

19. Lee's grandfather likes to work in the yard on the weekends. If he spends two hours and twenty minutes in the yard and finishes at 3:30 P.M., what time did he begin working in the yard?

20. Ashley baby-sits for a family in her neighborhood. Tuesday night she stayed with the children for three and a half hours. She started her baby-sitting job at 6:20 P.M. What time did Ashley finish baby-sitting on Tuesday night?

Copyright© 2009 www.mathnook.com

21. Casey and Abbey worked on a project for science class on Saturday. They started working after lunch at about 12:35 P.M. They finished their project at 5:45 P.M. How long did they spend working on their project?

22. Danny and Carl love to golf on Saturday mornings. Danny plans to meet Carl this Saturday at 10:40 A.M. If they golf for two hours and 25 minutes, what time will they be finished?

23. Luis plans to attend his son's football game this afternoon. He is flying in from out of town and will arrive at the airport at 3:10 P.M. The football game will begin at 4:30 P.M. How long will Luis have to get to the game if he arrives at the airport on time?

24. Frank began taking his math test at 10:05 A.M. If he finished his test at 10:55 A.M., how long did it take him to finish his test?

25. Sunday afternoon Maria and her family went to the park downtown. They had a picnic lunch and played games while they were there. They arrived at the park at 12:00 P.M. They were at the park for about two hours and forty minutes. What time did they leave the park?

Copyright© 2009 www.mathnook.com

Elapsed Time with Clocks
Answer Key

1. 8:30 A.M.
2. 3:20 P.M.
3. 2 hours 35 minutes
4. 2 hours 20 minutes
5. 3:50 P.M.
6. 1 hour 45 minutes
7. 3 hours 30 minutes
8. 9 hours 30 minutes
9. 11:15 A.M.
10. 2:40 P.M.
11. 2:50 P.M.
12. 2 hours 30 minutes
13. 1:45 P.M.
14. 2:55 P.M.
15. 3:50 P.M.
16. 4 hours 30 minutes
17. 6 hours 50 minutes
18. 7:40 P.M.
19. 1:10 P.M.
20. 9:50 P.M.
21. 5 hours 10 minutes
22. 1:05 P.M.
23. 1 hour 20 minutes
24. 50 minutes
25. 2:40 P.M.

Copyright© 2009 www.mathnook.com